APPLE

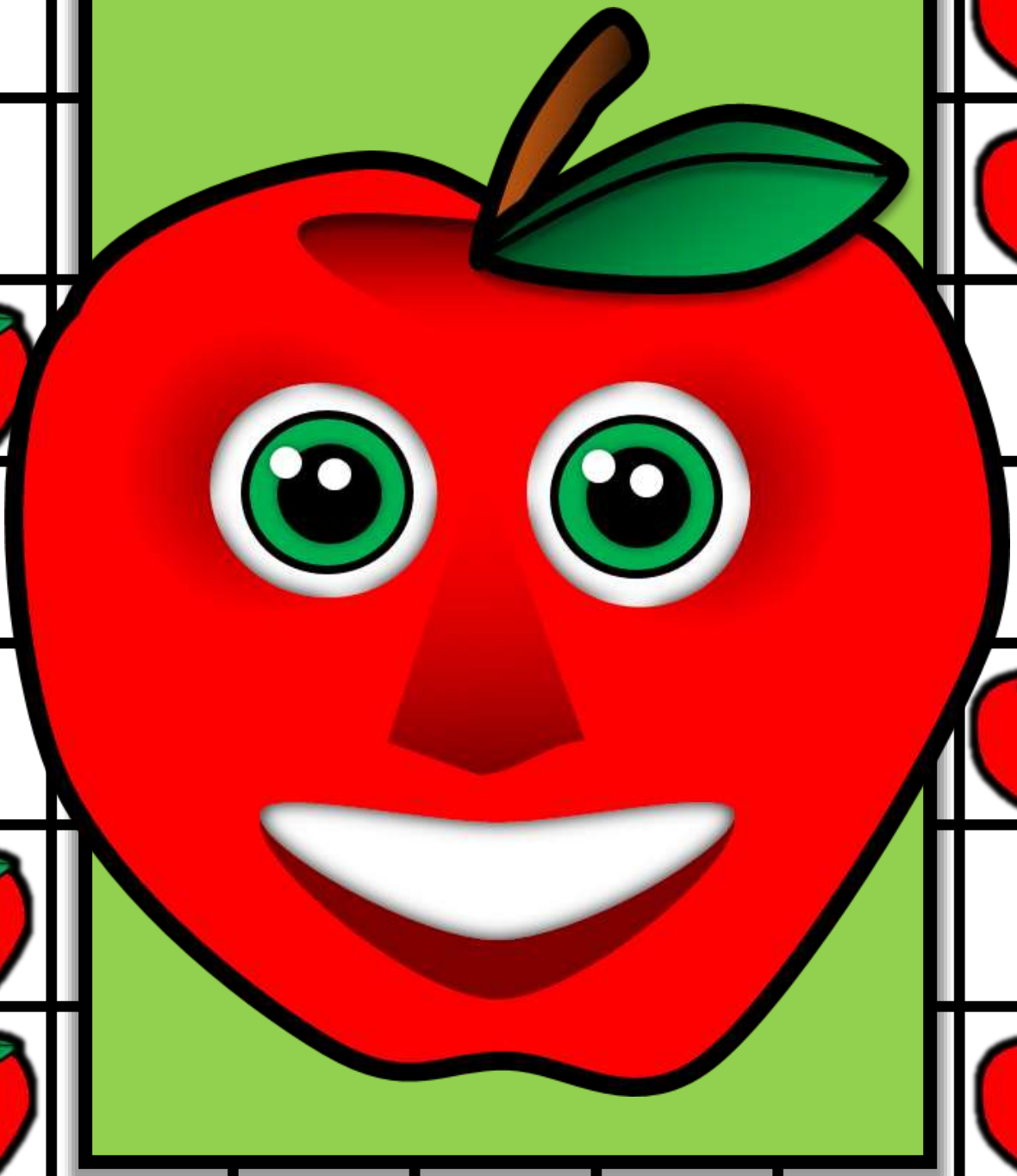

10 FRAMES

Name: _____

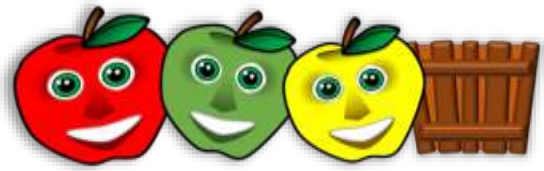

10 FRAMES

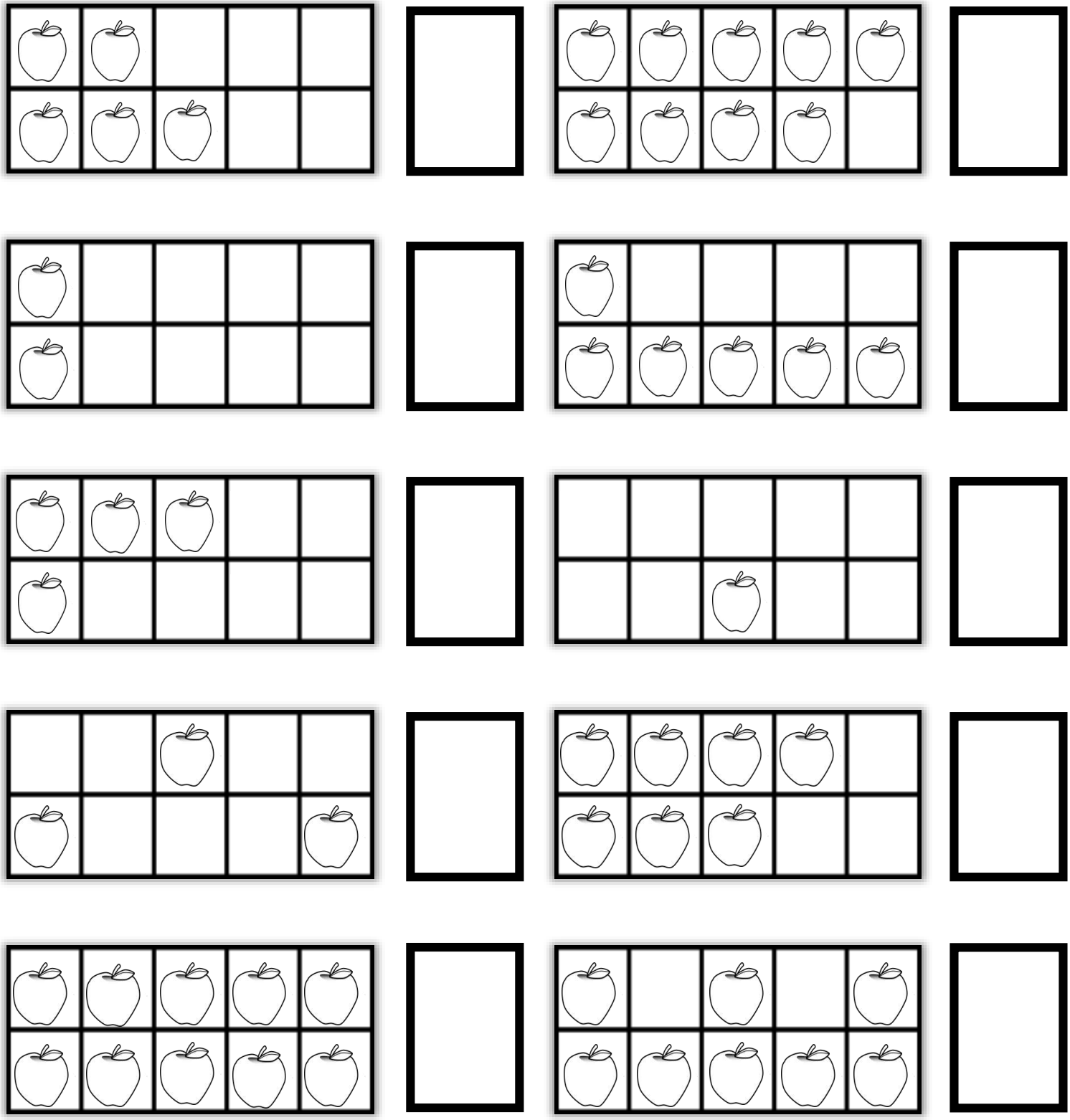

Write down the number of apples in each set.

ESL KIDZ Copyright © 2015. All rights reserved.
www.eslkidz.com

Name: _____

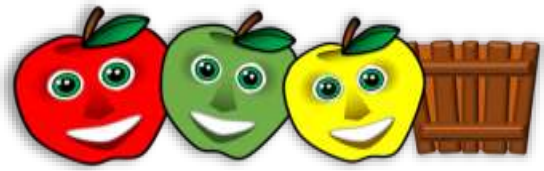

10 FRAMES

Draw the number of apples in each set.

					5										1				
					3										8				
					10										6				
					2										9				
					7										4				

ESL KIDZ Copyright © 2015. All rights reserved.
www.eslkidz.com

Name: _____

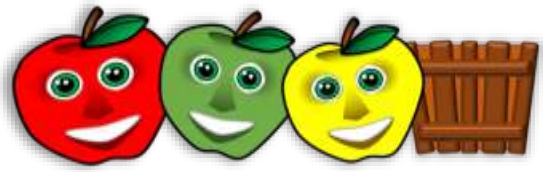

10 FRAMES

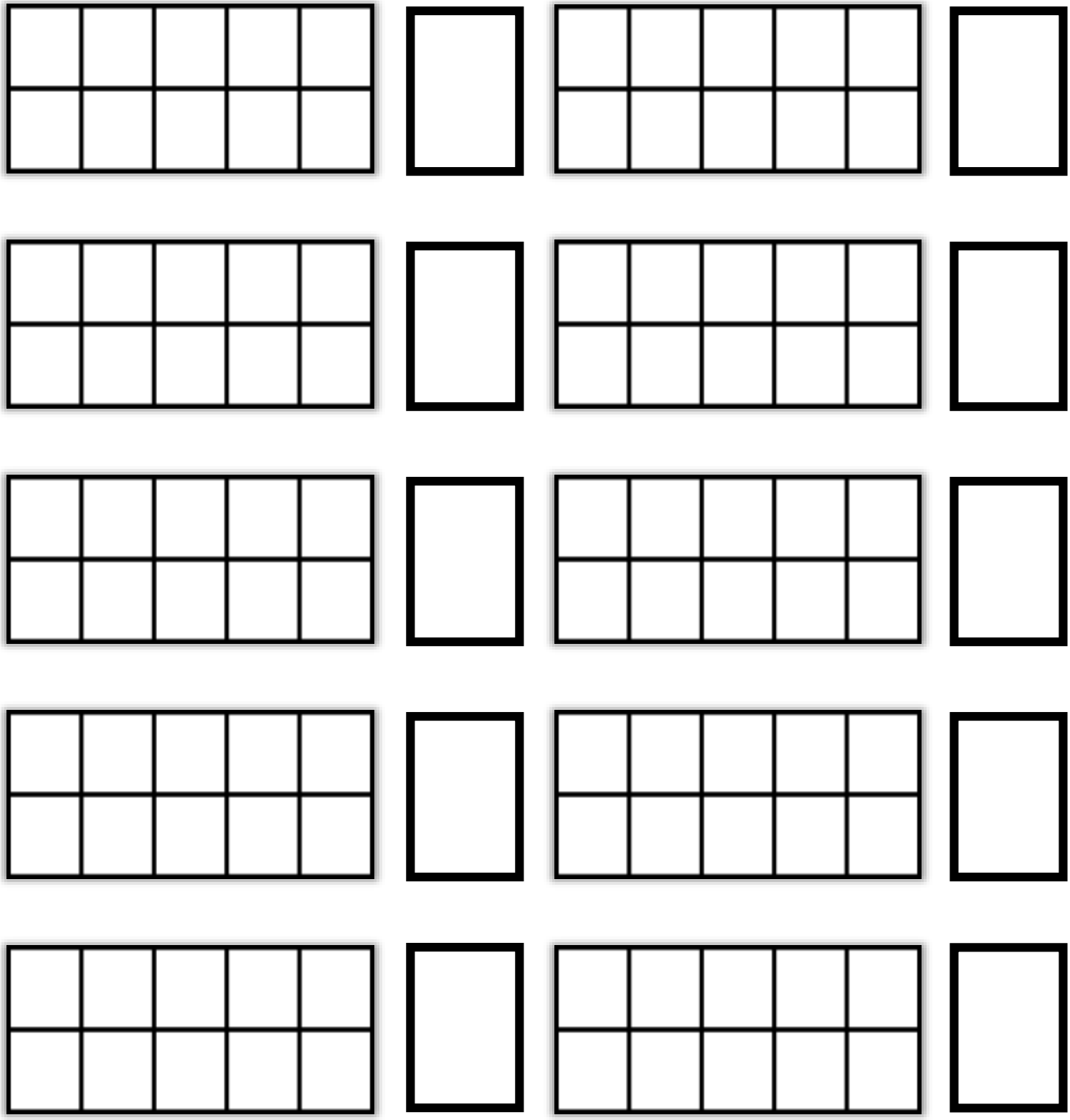

Blank 10 frame template sheet

ESL KIDZ Copyright © 2015. All rights reserved.
www.eslkidz.com

Name: _____

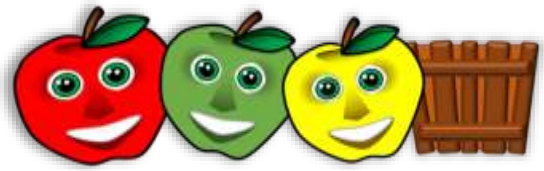

10 FRAMES

Complete the 10 frame and fill in the missing numbers.

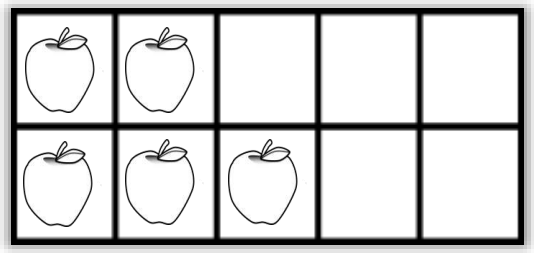

___ + ___ = 10

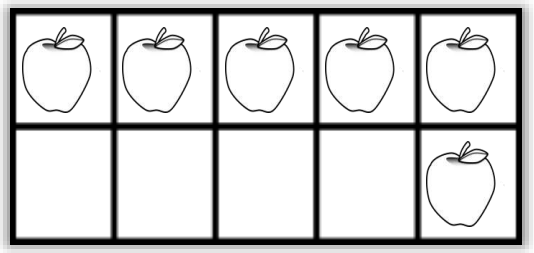

___ + ___ = 10

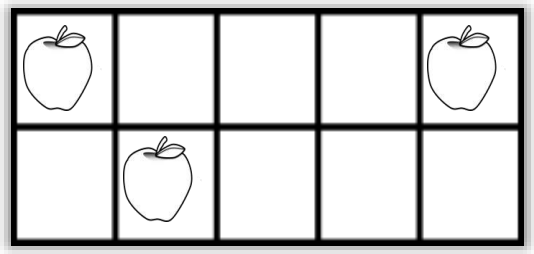

___ + ___ = 10

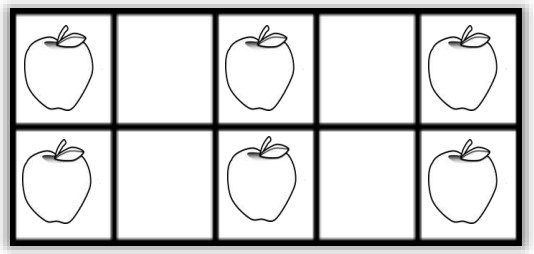

___ + ___ = 10

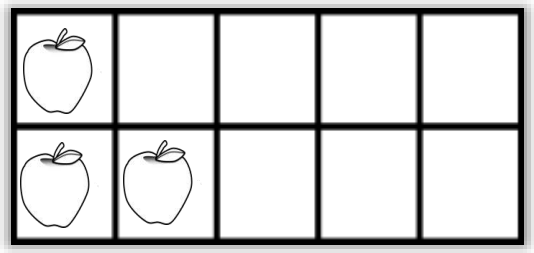

___ + ___ = 10

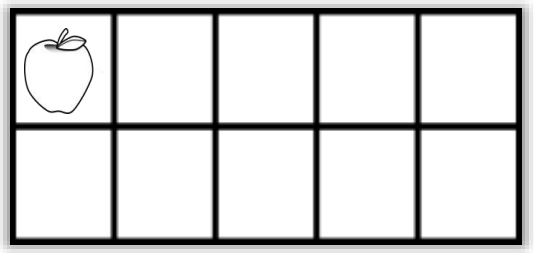

___ + ___ = 10

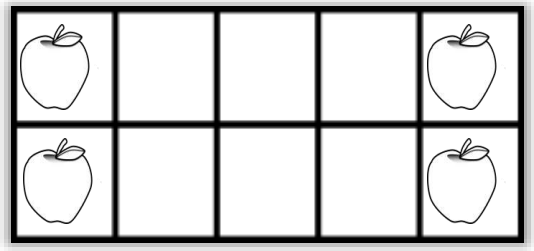

___ + ___ = 10

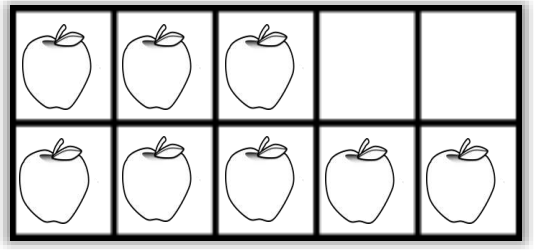

___ + ___ = 10

ESL KIDZ Copyright © 2015. All rights reserved.
www.eslkidz.com

Name: _____

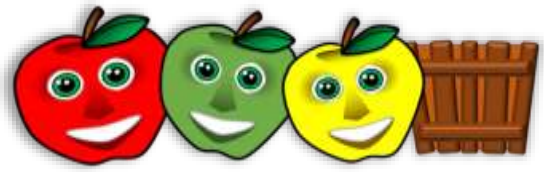

10 FRAMES

Blank 10 frame board and addition practice.

____ + ____ = ____

____ + ____ = ____

____ + ____ = ____

____ + ____ = ____

____ + ____ = ____

____ + ____ = ____

____ + ____ = ____

____ + ____ = ____

ESL KIDZ Copyright © 2015. All rights reserved.
www.eslkidz.com

Draw the number of apples in the box

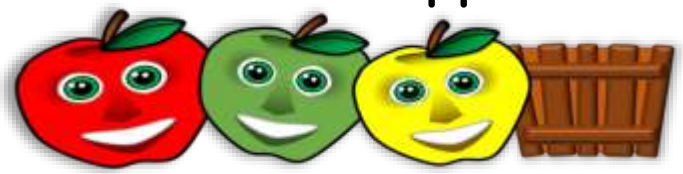

Red, yellow, and green apples

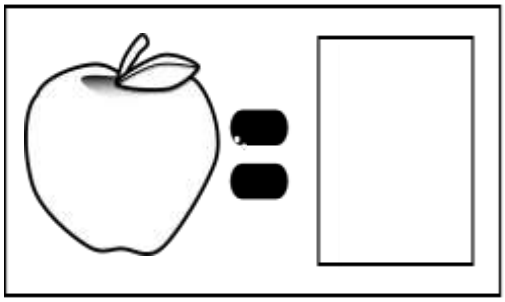

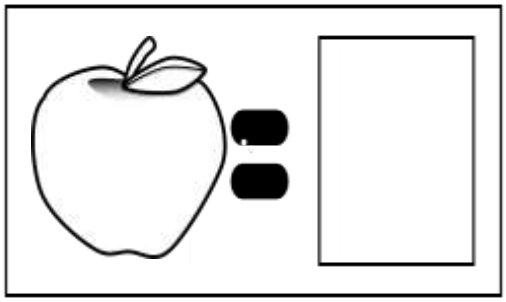

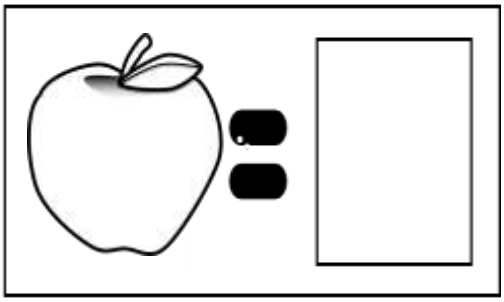

ESL KIDZ Copyright © 2015. All rights reserved.
www.eslkidz.com

Color the apples on the apple tree

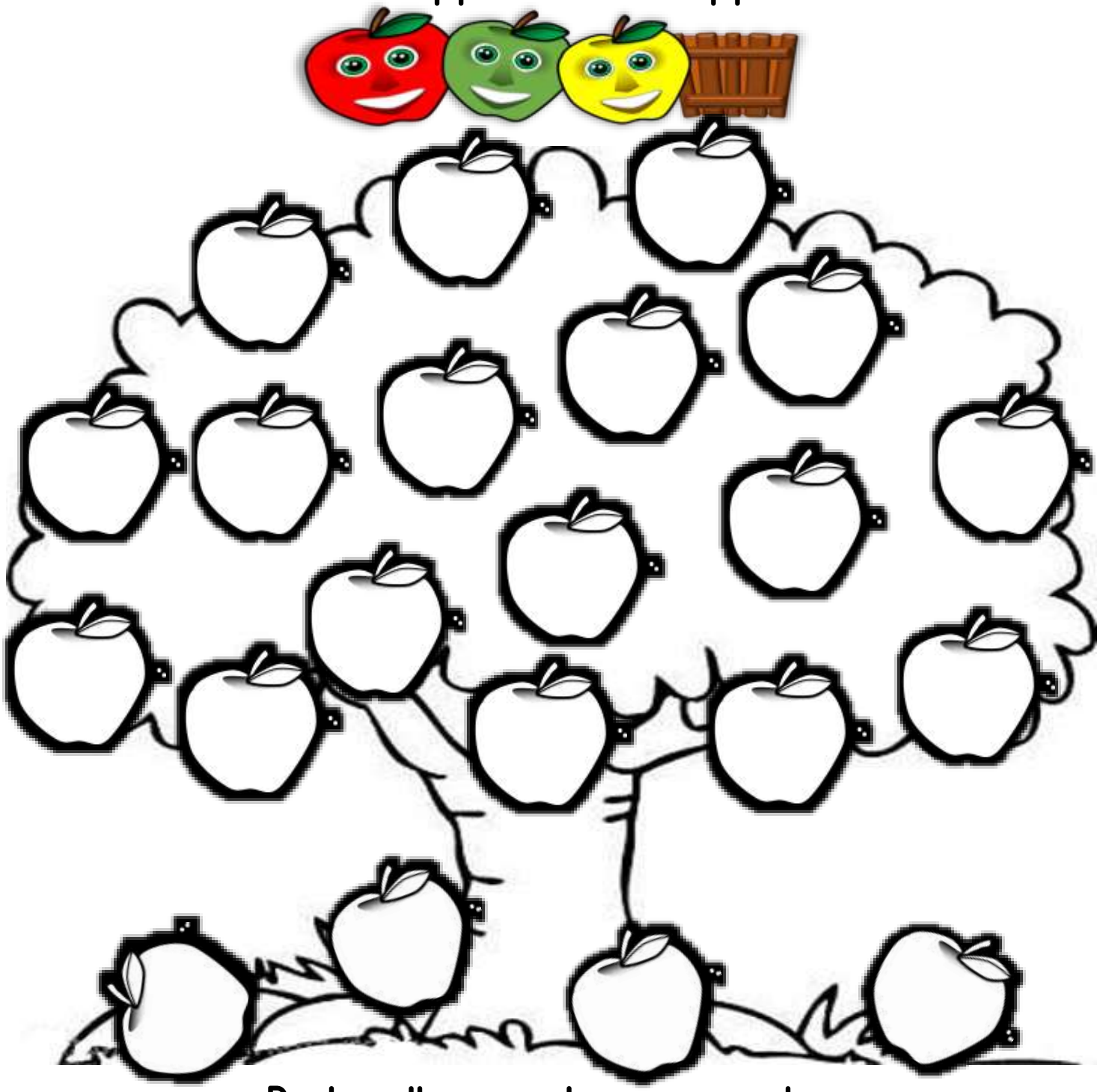

Red, yellow, and green apples

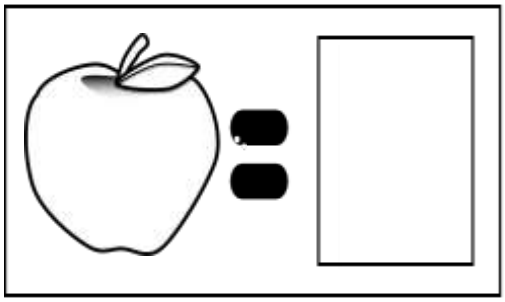

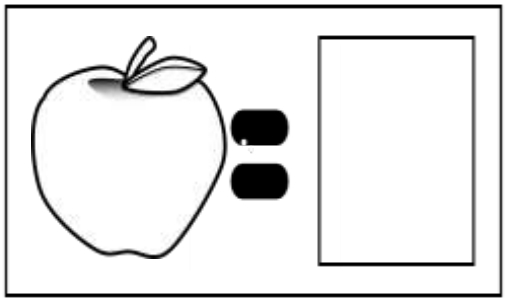

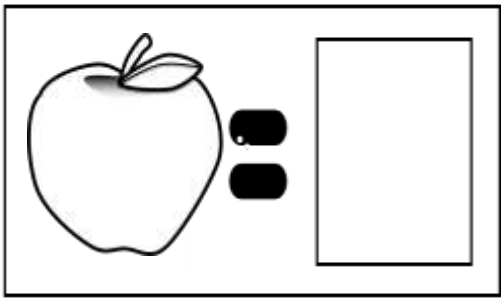

ESL KIDZ Copyright © 2015. All rights reserved.
www.eslkidz.com

CHECK OUT MORE OF OUR WORKSHEETS!

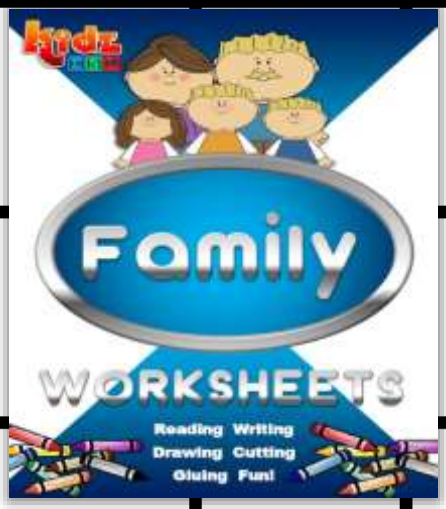

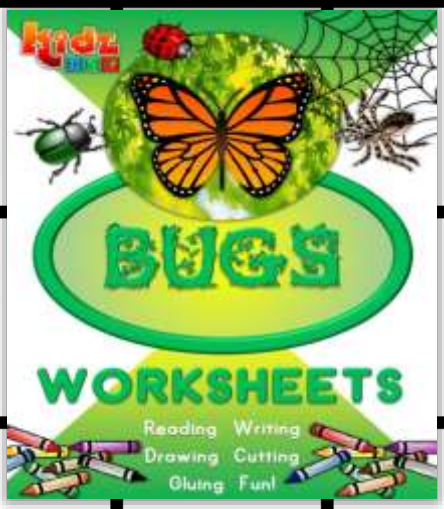

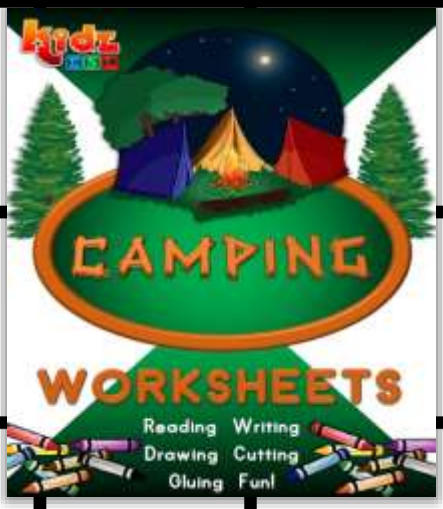

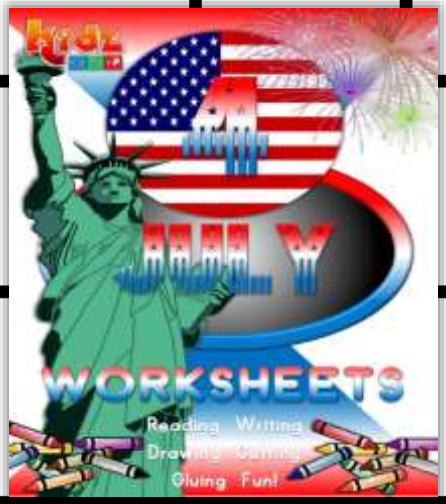

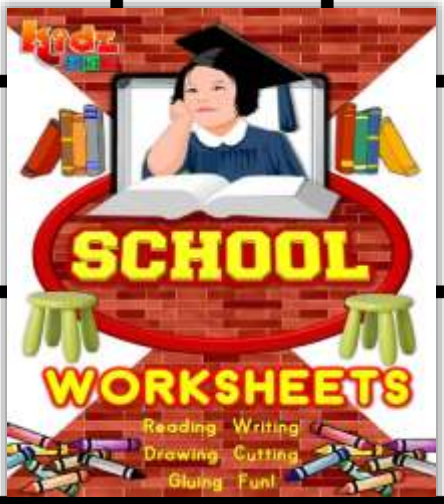

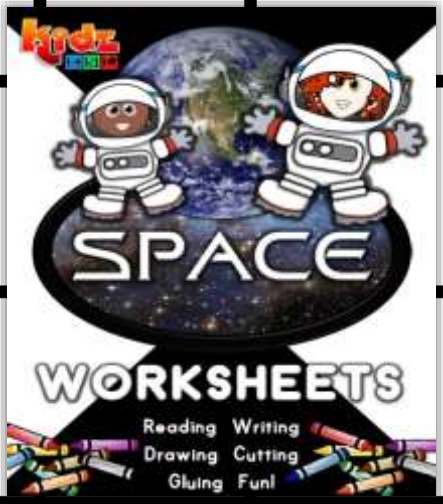

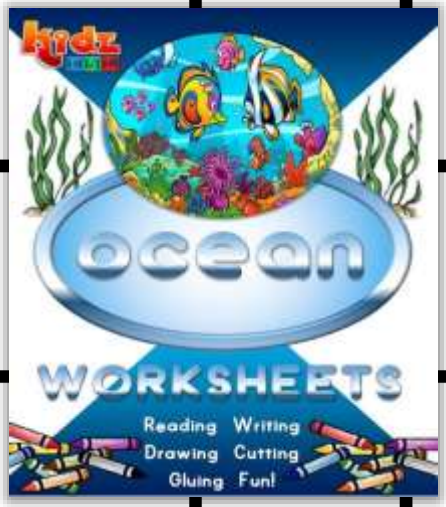

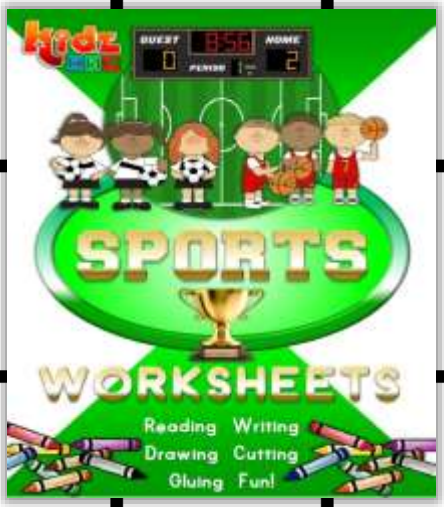

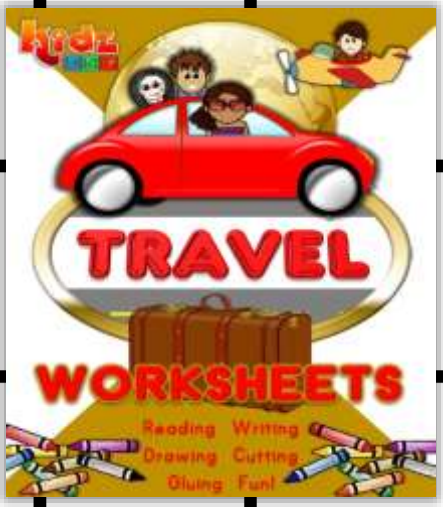