How many space objects are in each box?

SPACE

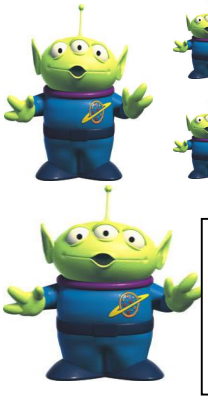

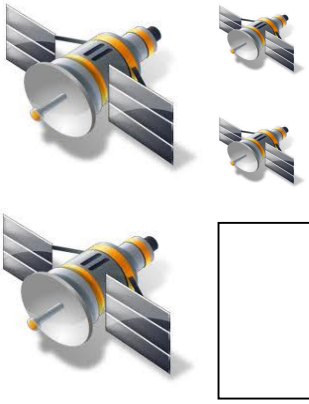

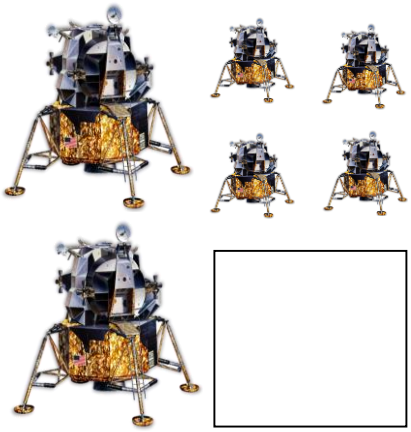

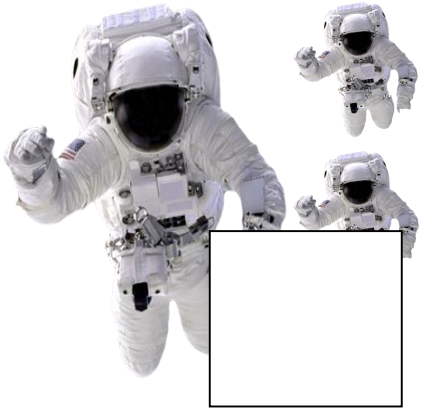

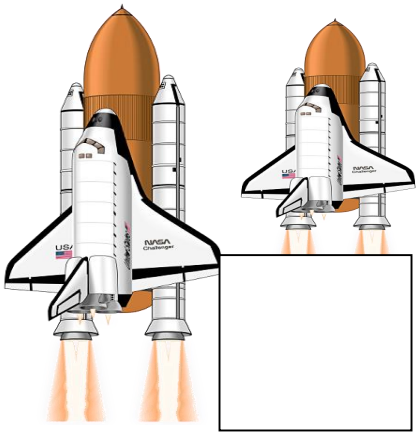

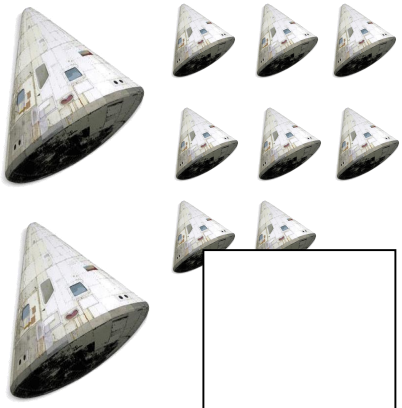

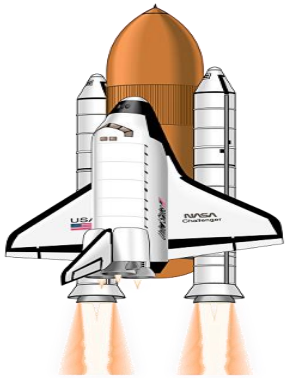

1	2	3	4	5
6	7	8	9	10

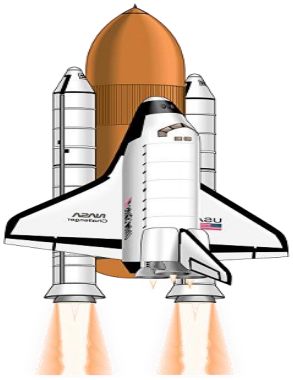

ESL KIDZ Copyright © 2015. All rights reserved.
www.eslkidz.com