How many St. Patrick's Day objects are in each box?

St Patrick's Day

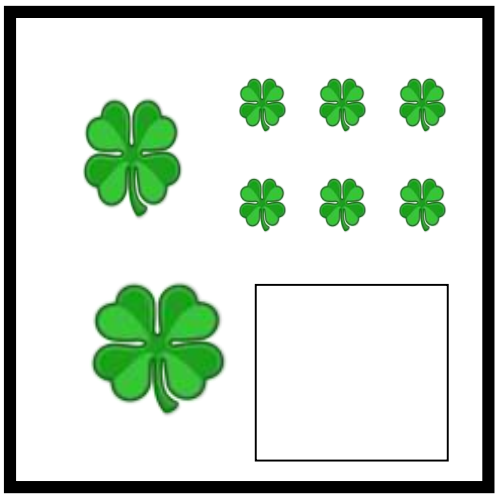

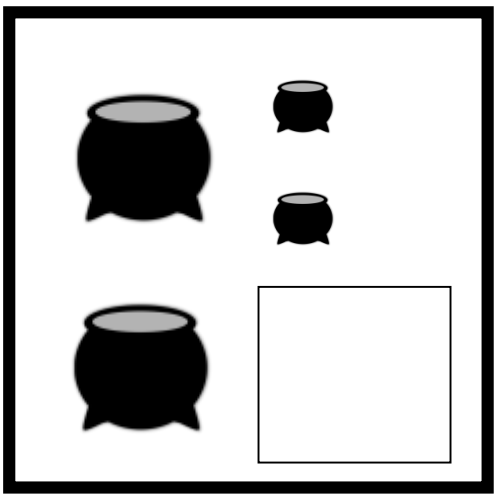

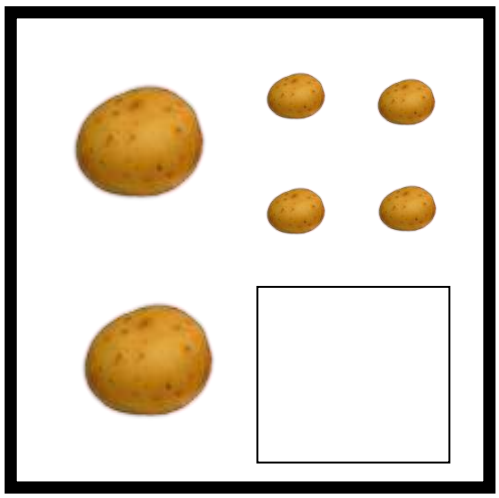

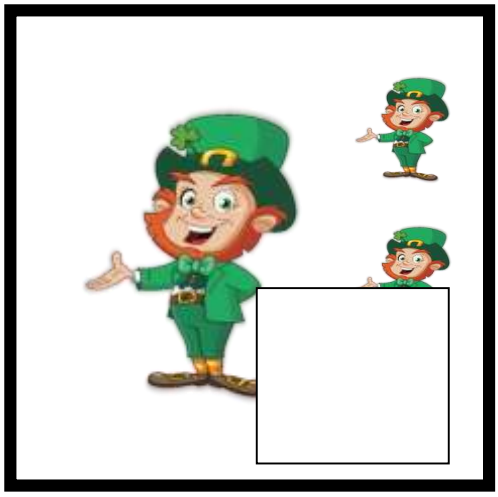

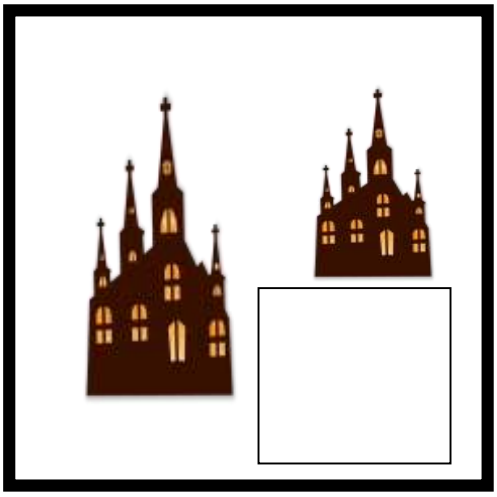

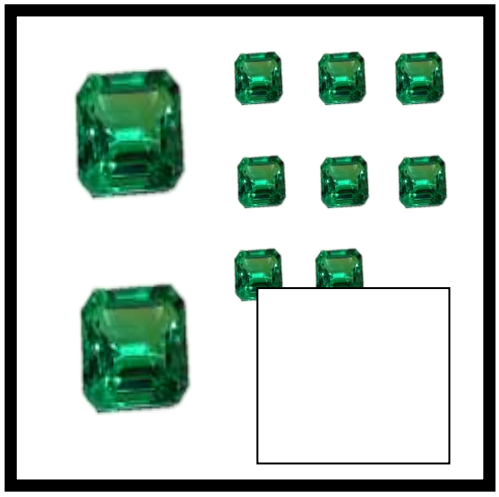

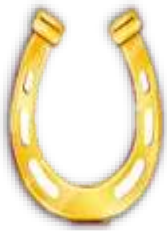

1	2	3	4	5
6	7	8	9	10

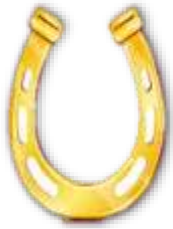

ESL KIDZ Copyright © 2015. All rights reserved.
www.eslkidz.com

CHECK OUT MORE OF OUR WORKSHEETS!

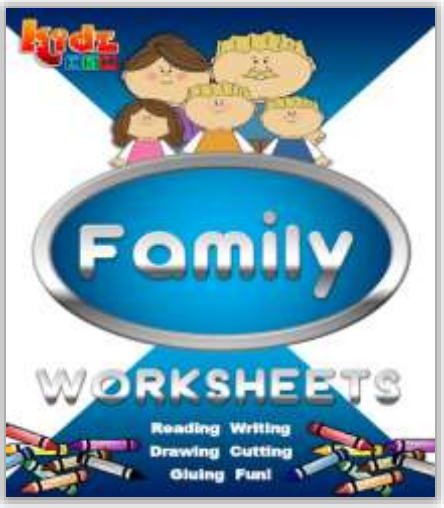

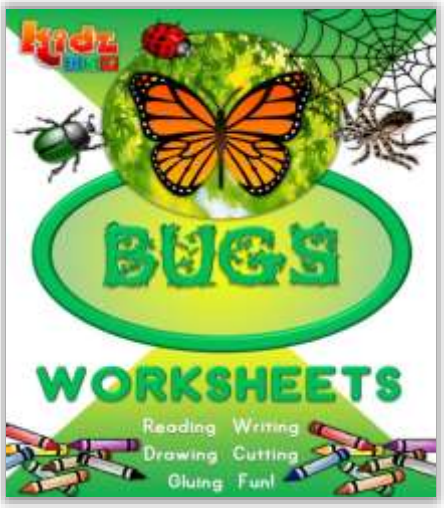

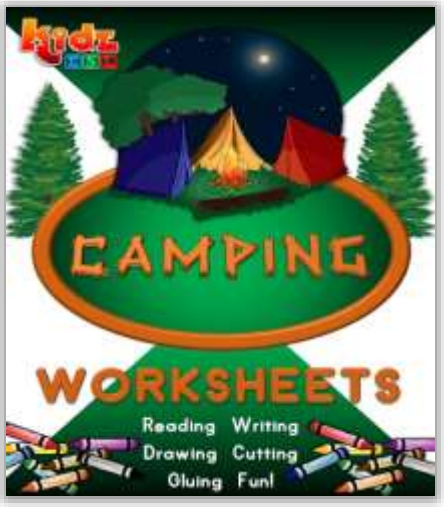

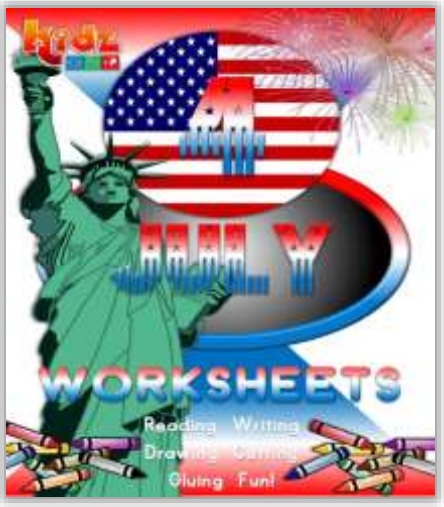

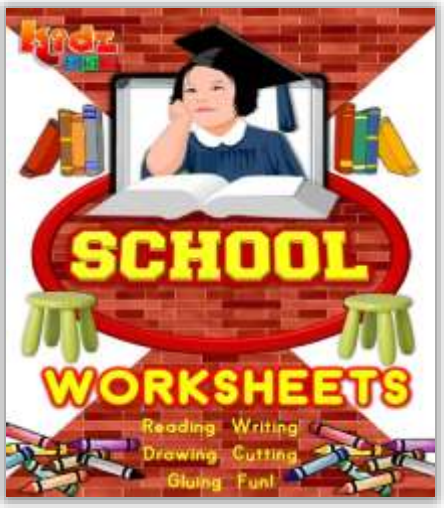

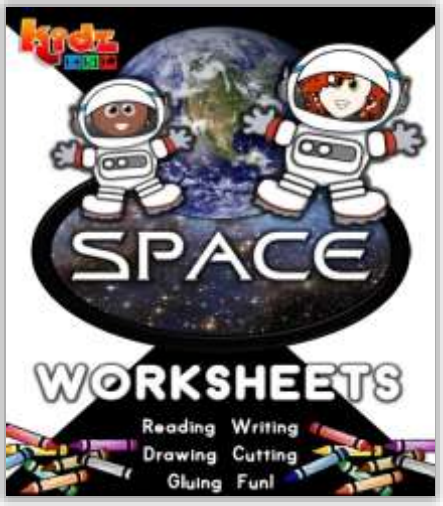

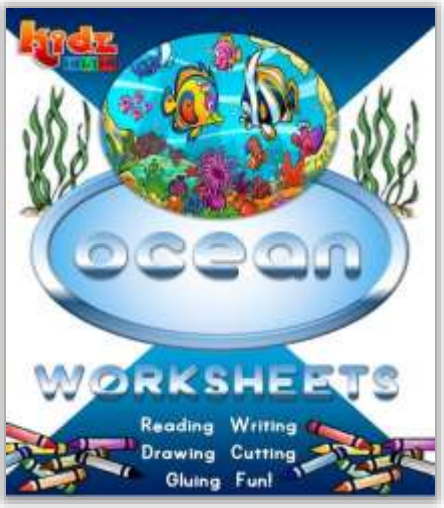

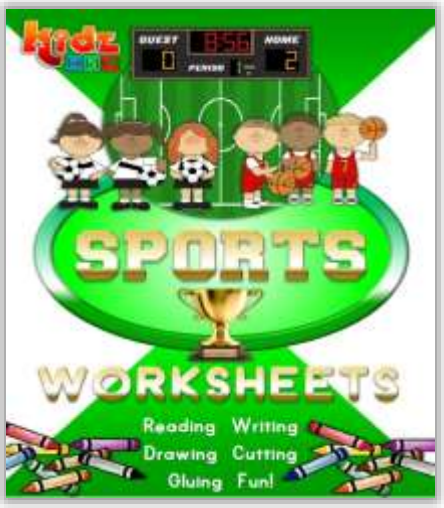

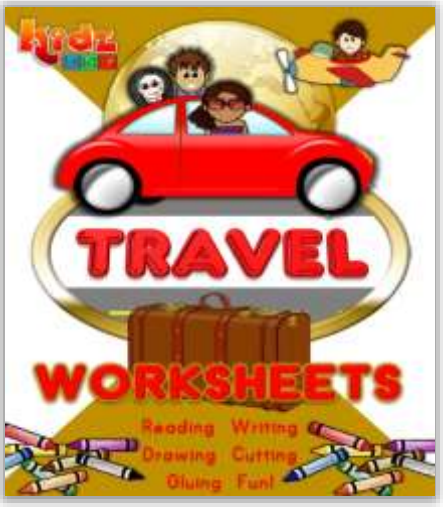

ESL KIDZ Copyright © 2015. All rights reserved.

www.eslkidz.com